welk cijfer moet op de plek van de punt staan?

	1 2 . 4 5 6 7 8	2
	1 2 3 4 5 . 7 8	4
	1 2 3 . 5 6 7 8	6
	1 2 3 4 5 6 . 8	3
	1 2 3 4 . 6 7 8	5
	1 . 3 4 5 6 7 8	7

-ineke-

antwoorden:

	2
	4
	6
	3
	5
	7

-ineke-

-ineke-