Splitsen van 6.

	2 + . = 6	3
	4 + . = 6	4
	0 + . = 6	5
	1 + . = 6	6
	3 + . = 6	1
	5 + . = 6	2

Antwoorden: Splitsen van 6.

	3 + 3 = 6
	2 + 4 = 6
	1 + 5 = 6
	0 + 6 = 6
	5 + 1 = 6
	4 + 2 = 6

www.kleutergroep.nl