Splitsen van 10 a.

	6 + . = 10	2
	0 + . = 10	8
	2 + . = 10	10
	4 + . = 10	0
	9 + . = 10	4
	10 + . = 10	6

Antwoorden: Splitsen van 10 a.

	8 + 2 = 10
	2 + 8 = 10
	0 + 10 = 10
	10 + 0 = 10
	6 + 4 = 10
	4 + 6 = 10

www.kleutergroep.nl