Splitsen met 10. Werkblad 2.

	12 = 10 + .	0
	20 = 10 + .	2
	16 = 10 + .	8
	10 = 10 + .	3
	13 = 10 + .	6
	18 = 10 + .	10

Antwoorden: Splitsen met 10. werkblad 2.

	10 = 10 + 0
	12 = 10 + 2
	18 = 10 + 8
	13 = 10 + 3
	16 = 10 + 6
	20 = 10 + 10

www.kleutergroep.nl