Puntjessommen: erbij: werkblad 1

	2 + . = 3	1
	4 + . = 6	5
	1 + . = 4	6
	5 + . = 9	4
	3 + . = 8	3
	2 + . = 8	2

www.kleutergroep.nl

Antw: puntjessommen: erbij: werkblad 1

	2 + 1 = 6
	3 + 5 = 8
	2 + 6 = 8
	5 + 4 = 9
	1 + 3 = 4
	4 + 2 = 6

www.kleutergroep.nl