Sommen: eraf 3.

	10 – 3 =	4
	4 – 3 =	1
	7 – 3 =	7
	8 – 3 =	6
	5 – 3 =	5
	9 – 3 =	2

Antwoorden: eraf 3

	7 – 3 = 4
	4 – 3 = 1
	10 – 3 = 7
	9 – 3 = 6
	8 – 3 = 5
	5 – 3 = 2

www.kleutergroep.nl