Hoeveel knikkers weegt het fruit?

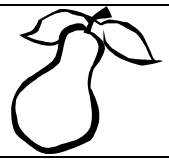	
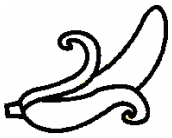	
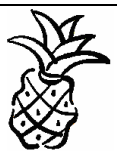	
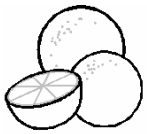	
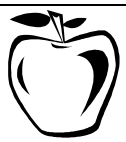	
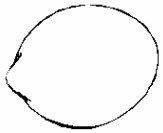	
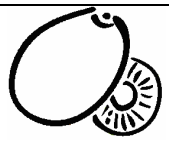	
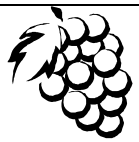	

Plak het fruit van zwaar naar licht op

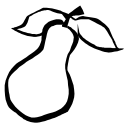	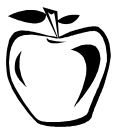	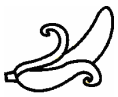	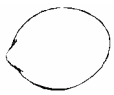	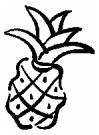	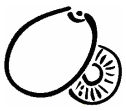	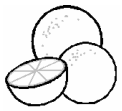	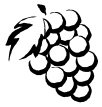