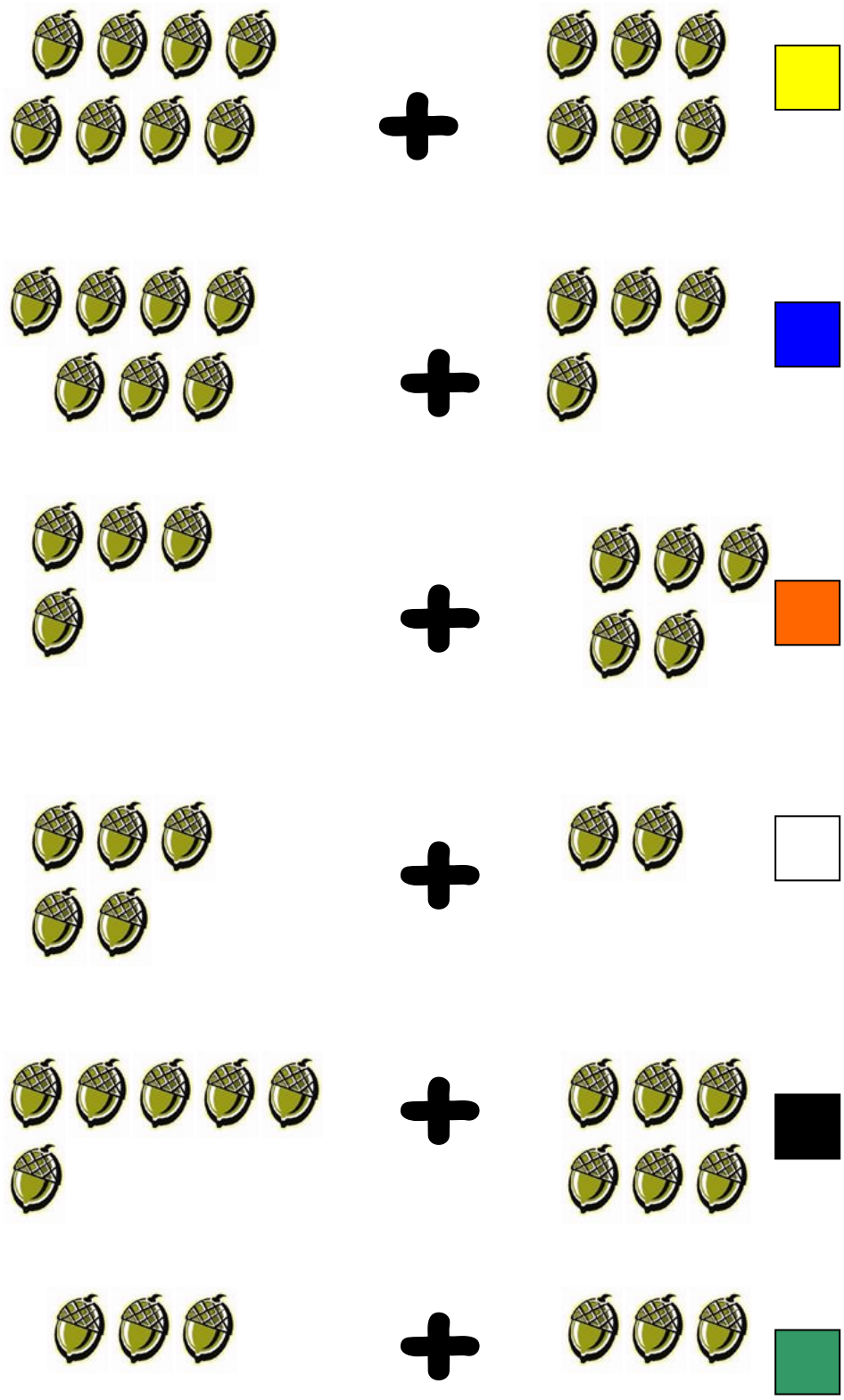

Hoeveel eikels zijn er?

	9
	12
	6
	14
	7
	11

	9
	12
	6
	14
	7
	11