bouwen: hoeveel spijkers in de plank?

	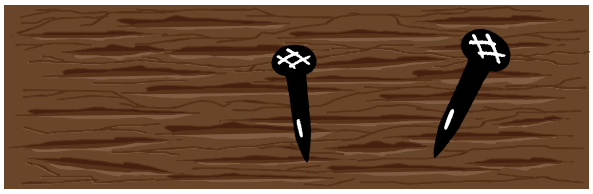	1
	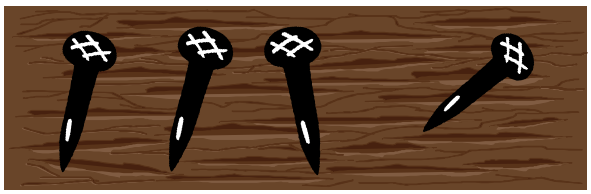	4
	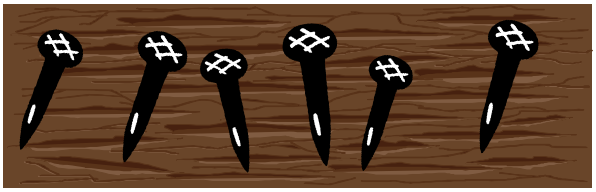	2
	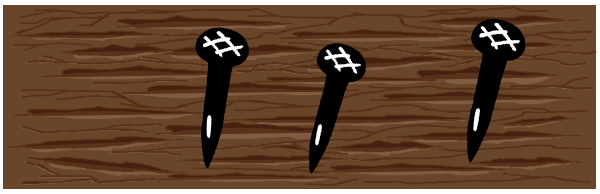	3
	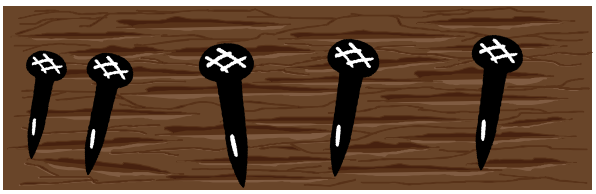	6
	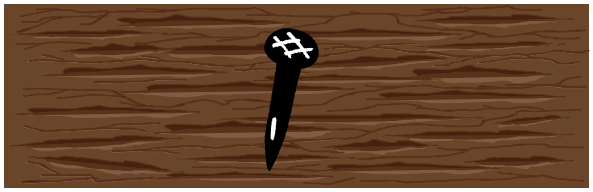	5

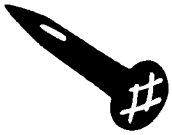

antwoorden: Hoeveel spijkers in de plank?
